Homework 1/22

complete each step and show the area model

2 × 1 Multiplication

NAME _____

1.

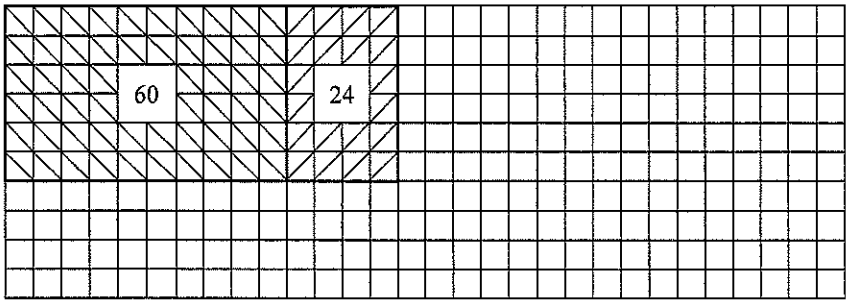

14 × 6

example

	10 + 4
×	6
	24
+	60
	84

2.

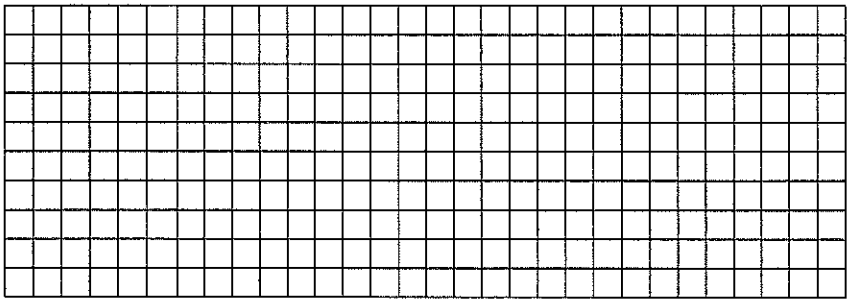

12 × 4

×	
+	

3.

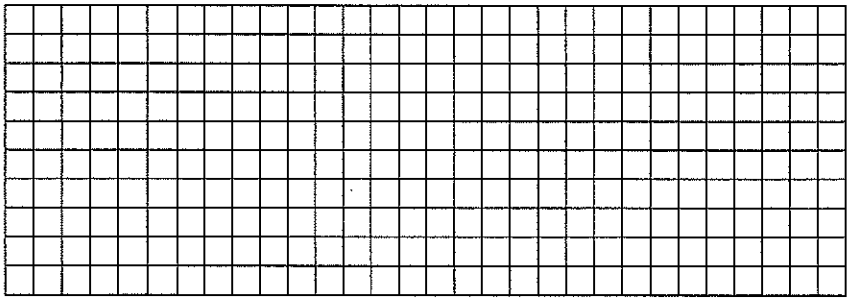

14 × 8

×	
+	

4.

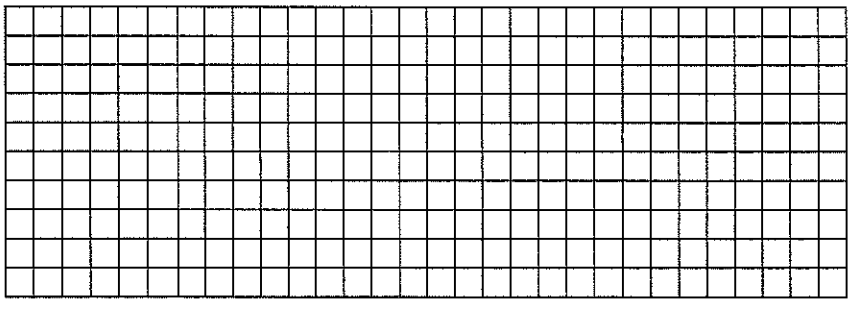

16 × 7

×	
+	

ILLUMINATIONS Resources for Teaching Math
© 2010 National Council of Teachers of Mathematics
http://illuminations.nctm.org

2 × 1 Multiplication

NAME_____

1.

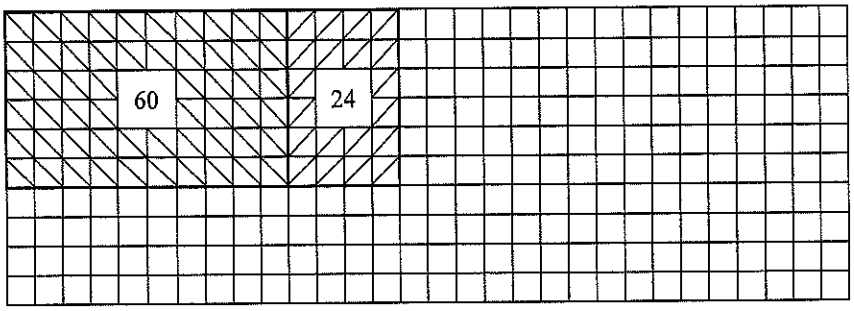

14 × 6

example

	10 + 4
×	6
	24
+	60
	84

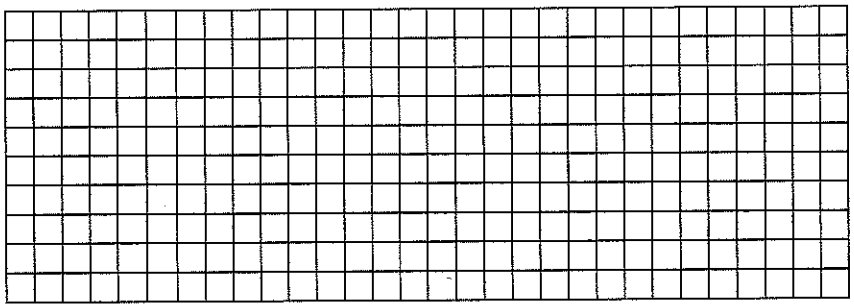

5 17 x 6

×	
+	

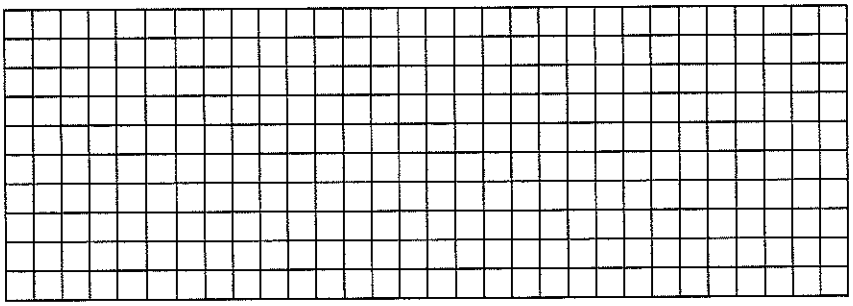

6 13 x 5

×	
+	

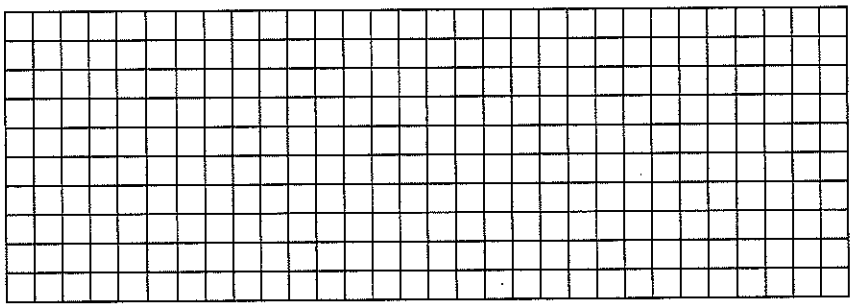

7 19 x 9

×	
+	

ILLUMINATIONS Resources for Teaching Math
© 2010 National Council of Teachers of Mathematics
http://illuminations.nctm.org