Homework 12/3/19 **Name: _____**

Directions: Use the grid to complete the multiplication problem. *Use colored pencils or different shades of your pencil to show the model.*

1)

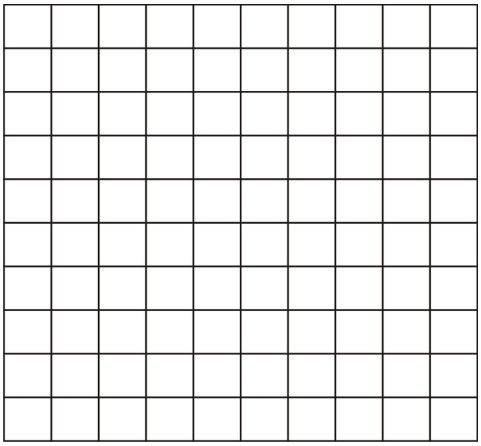

3 x 0.2 Area: _____

2)

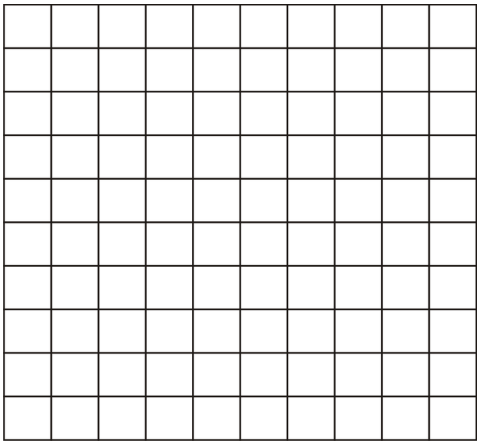

2 x 0.5 Area: _____

3)

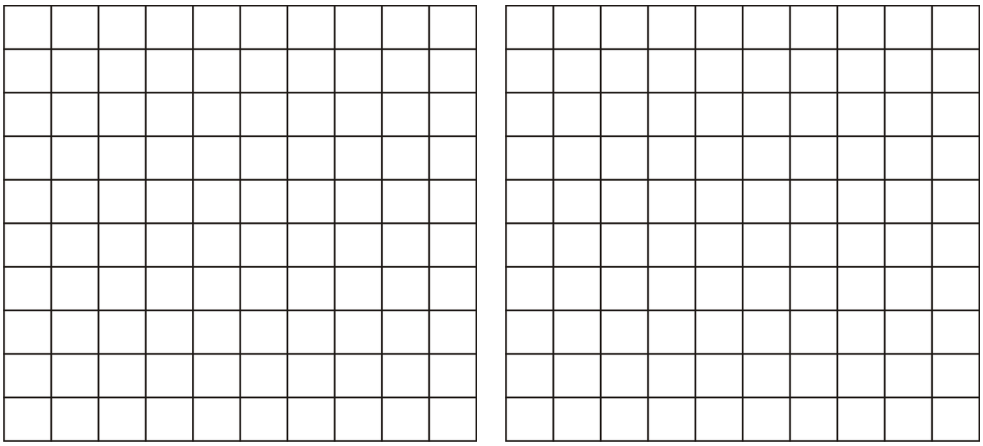

4 x 0.3 Area: _____

4)

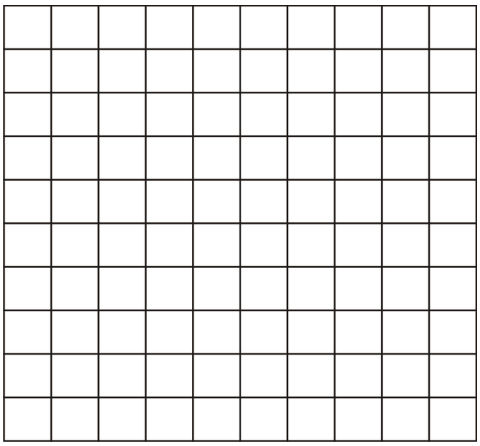

0.7 x 0.2 Area: _____

5)

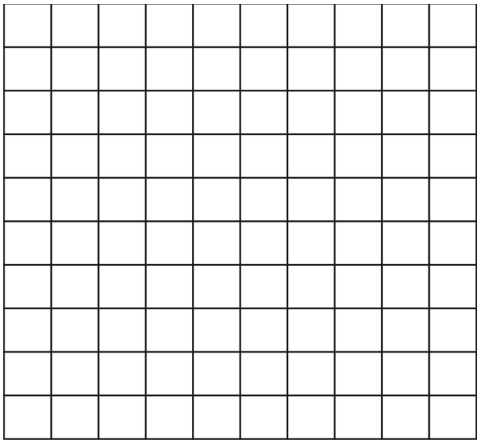

0.4 x 0.3 Area: _____

6)

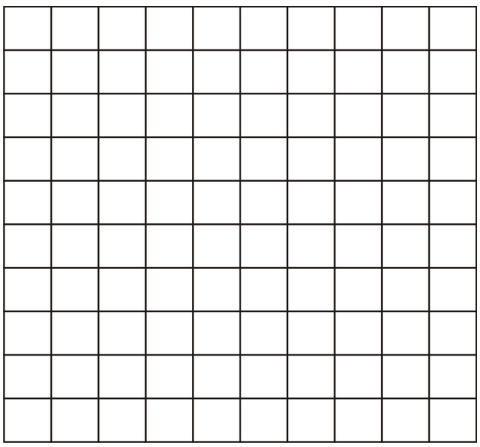

0.8 x 0.3 Area: _____